Name:

Kindergarten Booklet

Term 4 2021

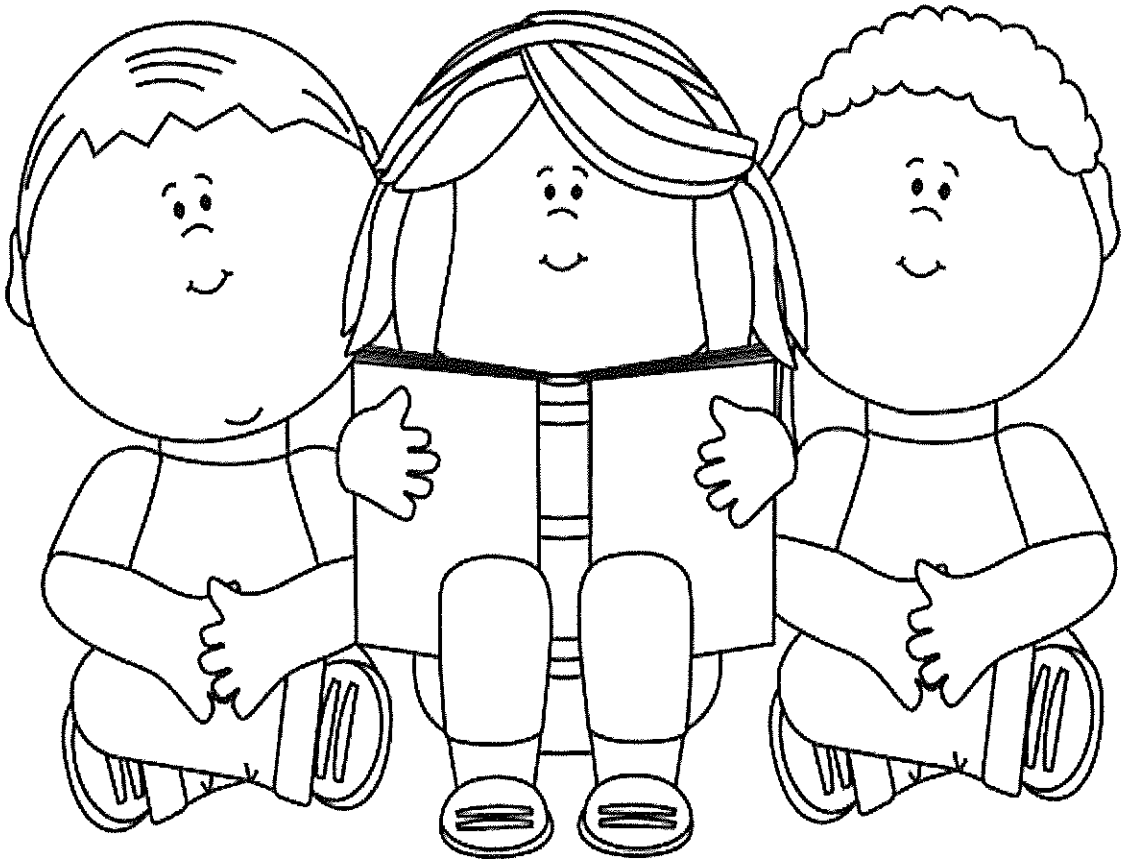

Term 4 Week 1

Each day complete Look, Cover, Write, Check. If this is too hard just practice reading the words. If this is easy try putting the words into sentences.

	Monday	Tuesday
get		
and		
she		
look		
said		
	Wednesday	**Thursday**
get		
and		
she		
look		
said		

Tuesday Week 1, Term 4

Ordering Coins

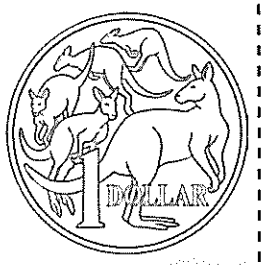

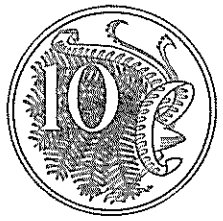

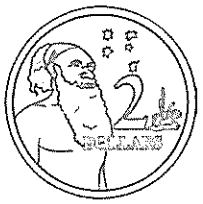

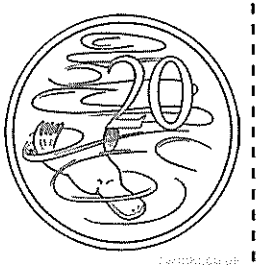

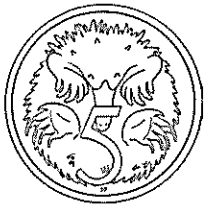

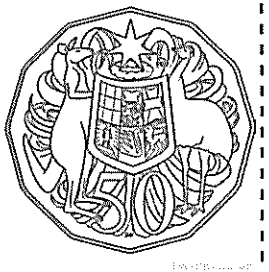

Cut and paste the Australian coins below and arrange them from smallest value to largest value in the boxes.

Smallest value

Largest value

twinkl.co.uk

Wednesday Week 1, Term 4

Subtraction

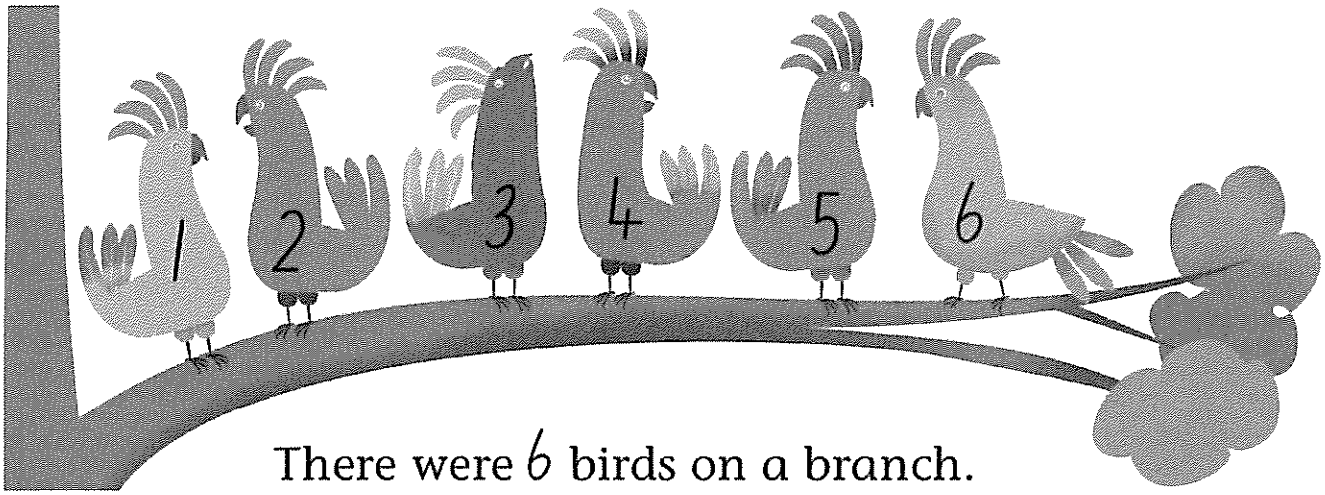

There were 6 birds on a branch.

If 1 bird flew away, how many would be left? ☐

If 3 birds flew away, how many would be left? ☐

If 2 birds flew away, how many would be left? ☐

If 4 birds flew away, how many would be left? ☐

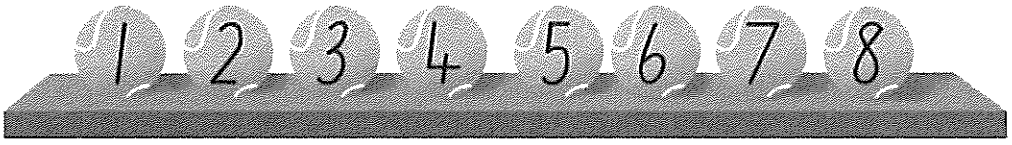

There were 8 balls on a shelf.

If 2 rolled off, how many would be left? ☐

If 4 rolled off, how many would be left? ☐

If 3 rolled off, how many would be left? ☐

Parts of a Kangaroo

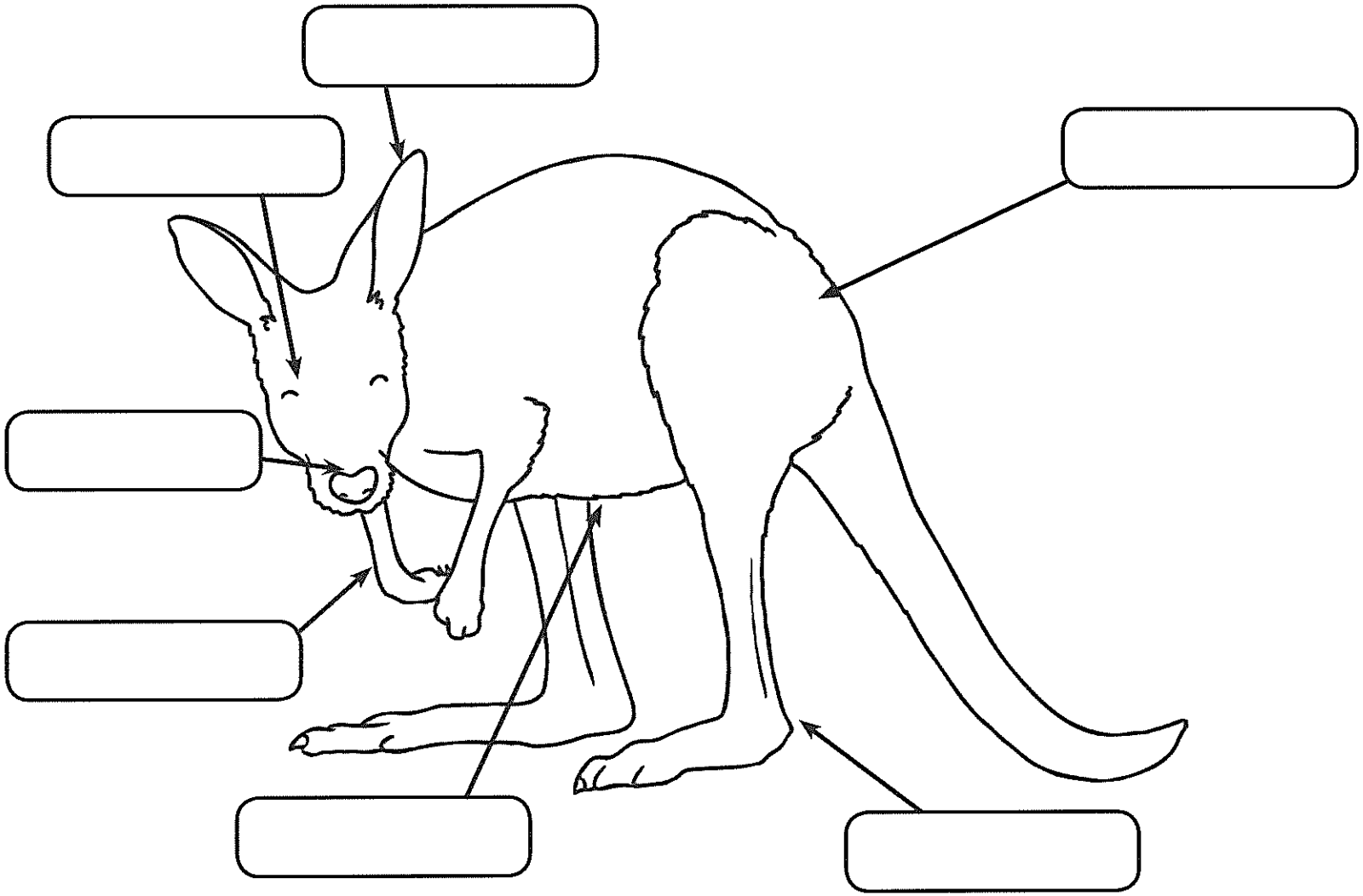

Word Bank

ears

snout

eyes

arms

legs

pouch

tail

fur

Thursday Week 1, Term 4

Friday Week 1, Term 4

Kindergarten

Week 2

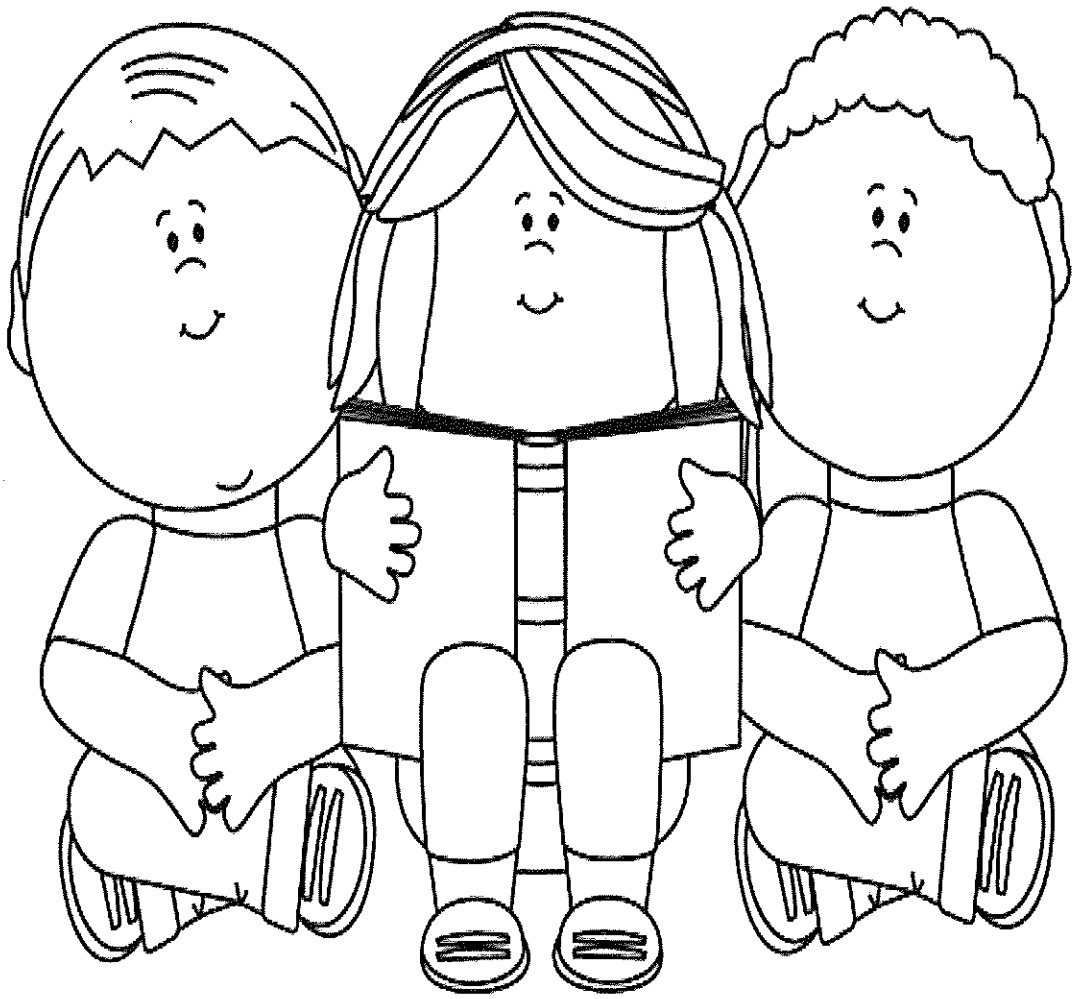

Term 4 Week 2

Each day complete Look, Cover, Write, Check. If this is too hard just practice reading the words. If this is easy try putting the words into sentences.

	Monday	Tuesday
him		
can		
with		
here		
was		
	Wednesday	Thursday
him		
can		
with		
here		
was		

Monday Week 2, Term 4

Ten Little Lights
Addition to 10 Colour by Number

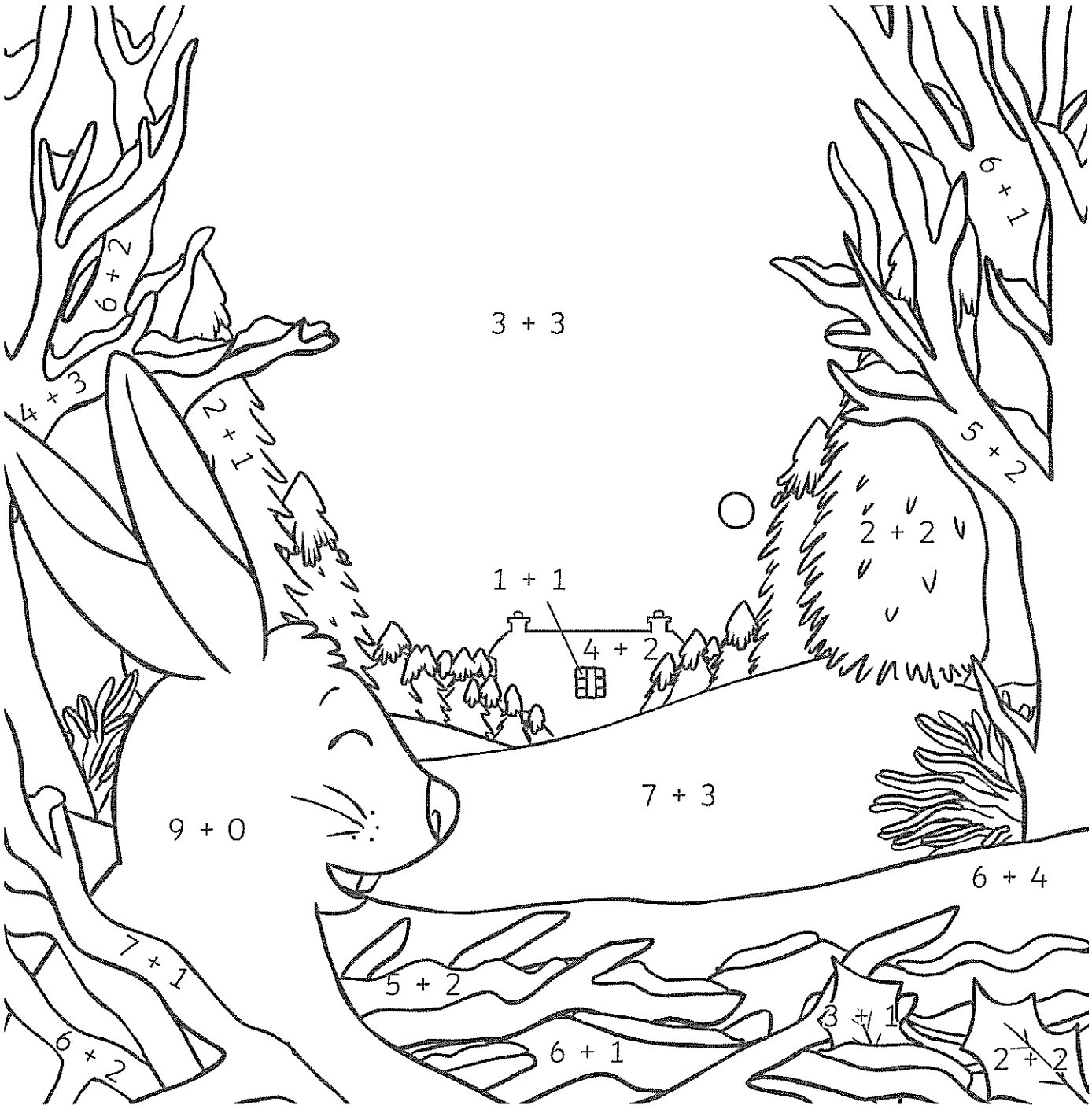

Solve the calculations to work out which colours to use.

yellow 1, 2	green 3, 4	dark blue 5, 6
dark brown 7, 8	light brown 9	white 10

What do we celebrate?

1 ▶ Watch the video about celebrations.

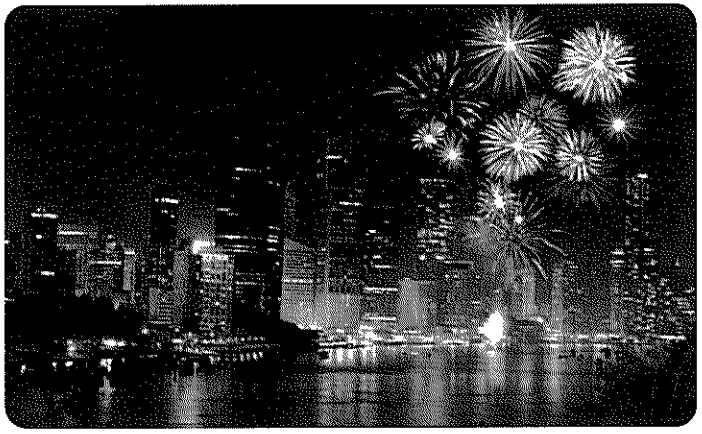

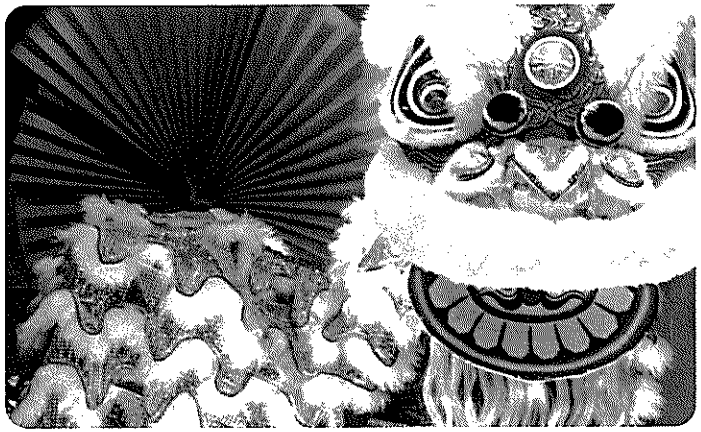

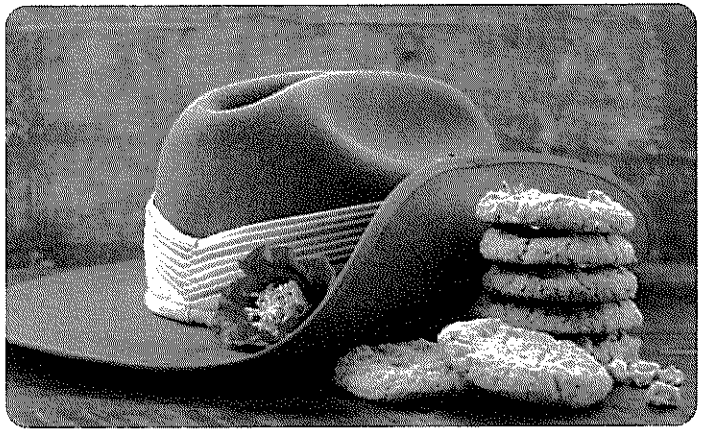

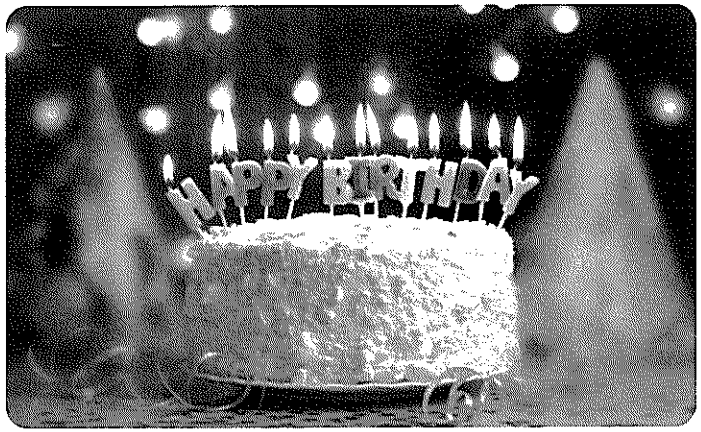

2 Everyone loves to celebrate. Talk about the things families in your class celebrate.

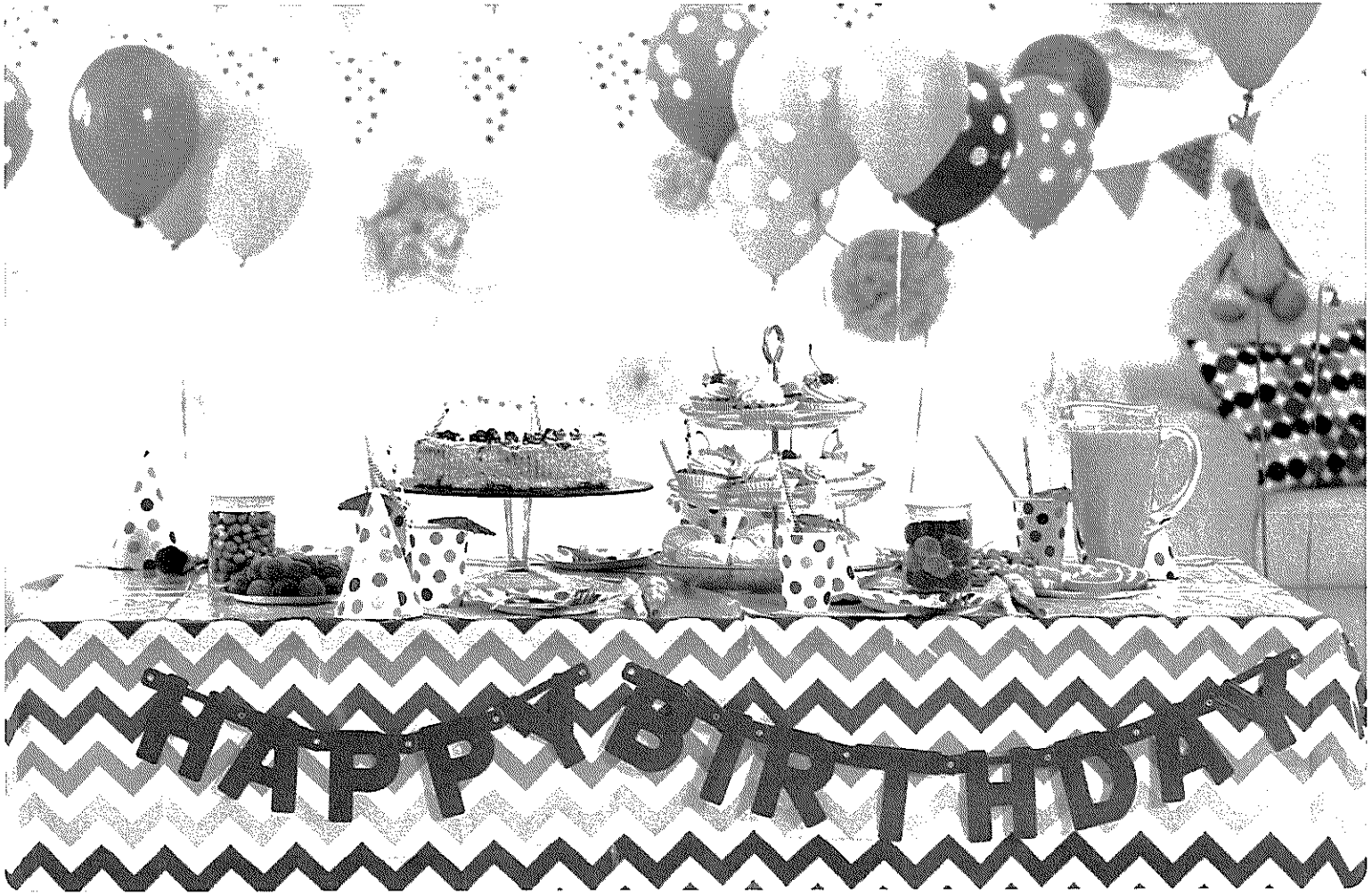

4 Birthdays also have many traditions.

Watch the video and name all the birthday traditions you see and hear.

5 Write or draw some traditions that you have for your birthday.

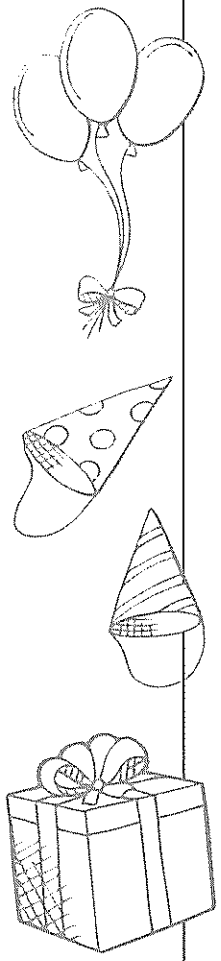

© Inquisitive Pty Ltd

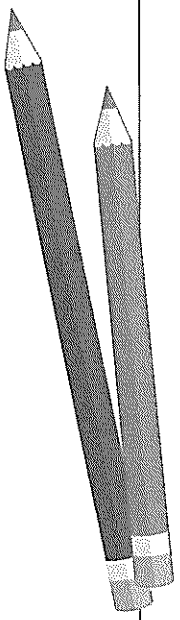

6 Sometimes families have their own celebrations and traditions.
For example, what do you do when a tooth falls out?

Write or draw about a celebration which is special to your family.

© Inquisitive Pty Ltd

Tuesday Week 2, Term 4

Calculate the Area

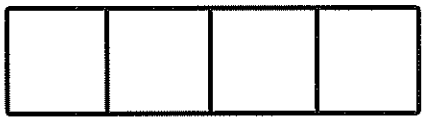

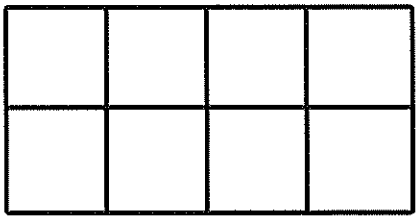

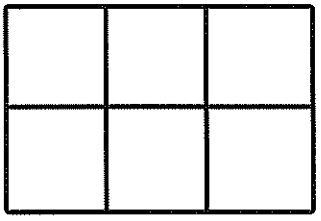

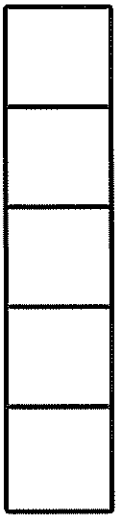

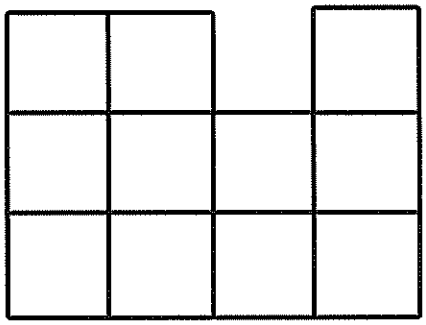

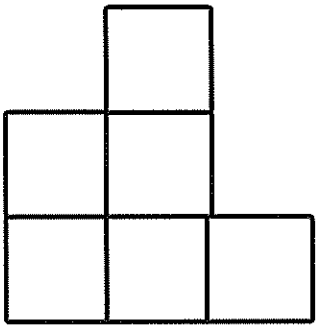

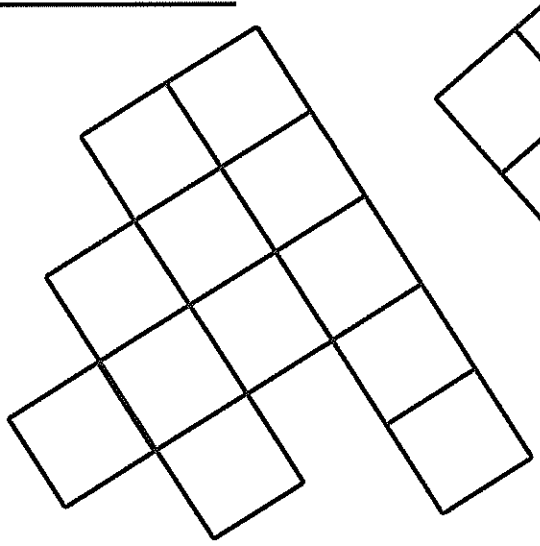

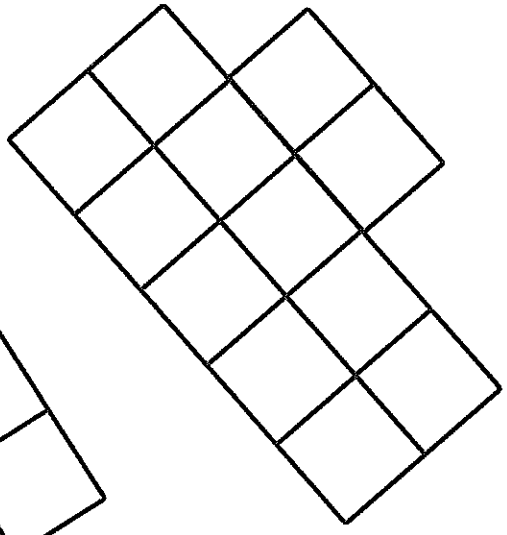

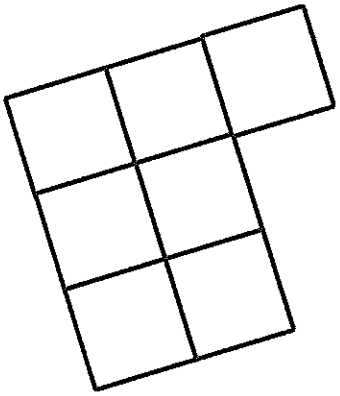

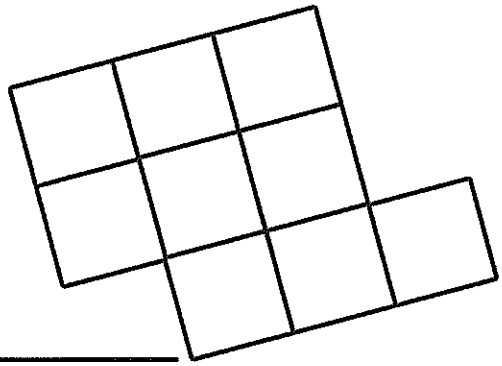

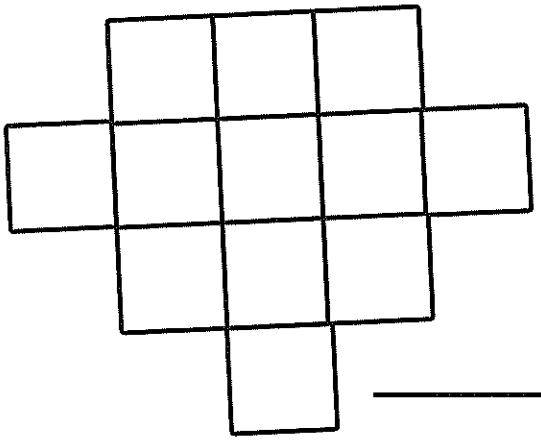

Copyright © Twinkl Ltd

Wednesday Week 2, Term 4

How many more?

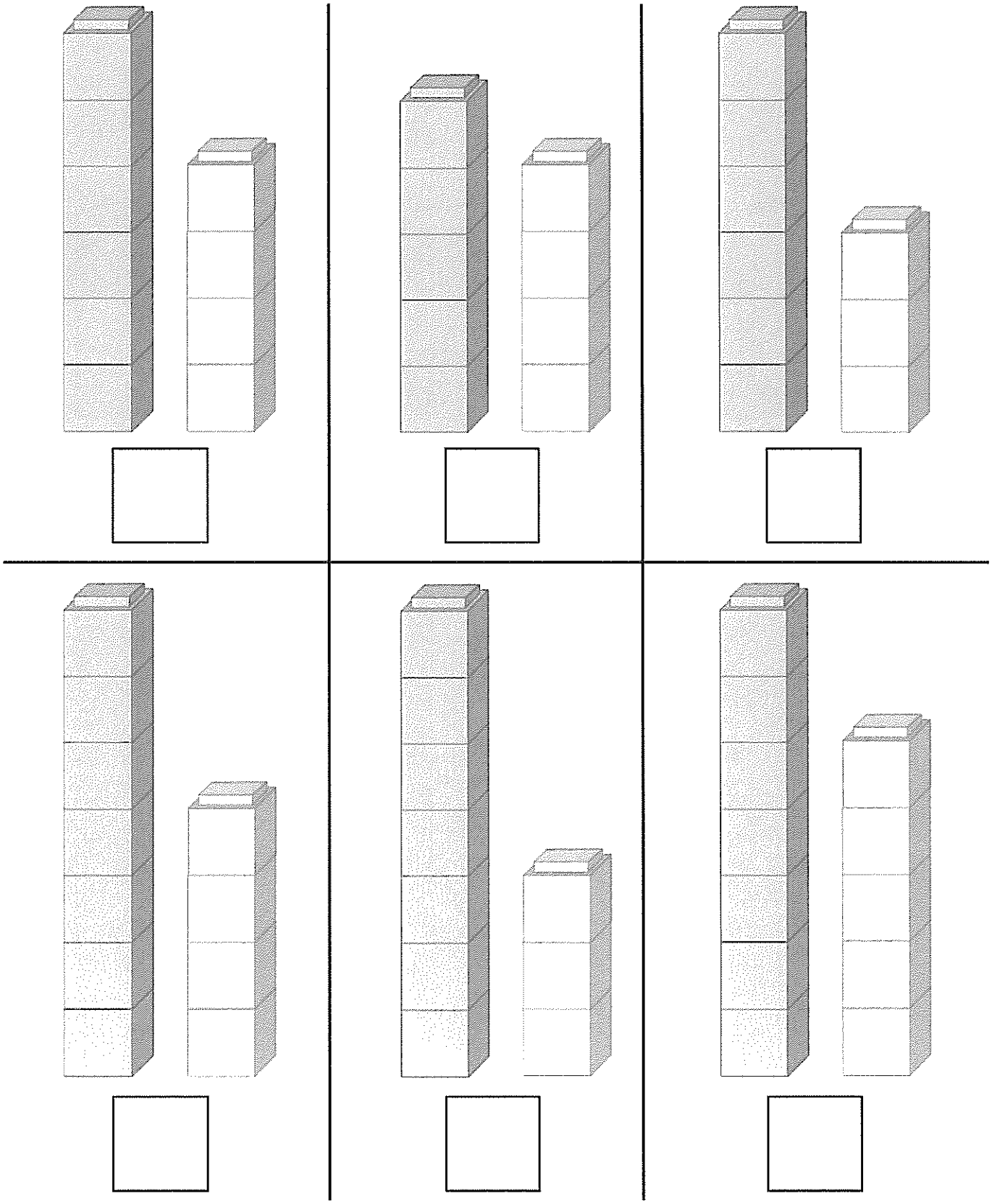

Count to find the difference between the orange cubes and the blue cubes.

Wednesday Sceince activity: Draw your favourite animal.
Label features of the animal eg. feathers, tail, eyes, beak, scales

Thursday Week 2, Term 4

Comparing areas

Colour the shape with the largest area.

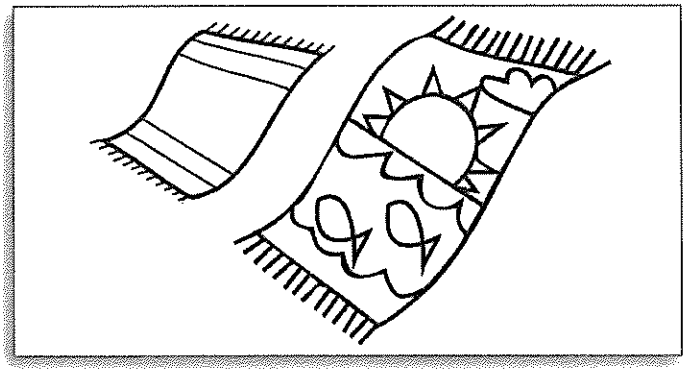

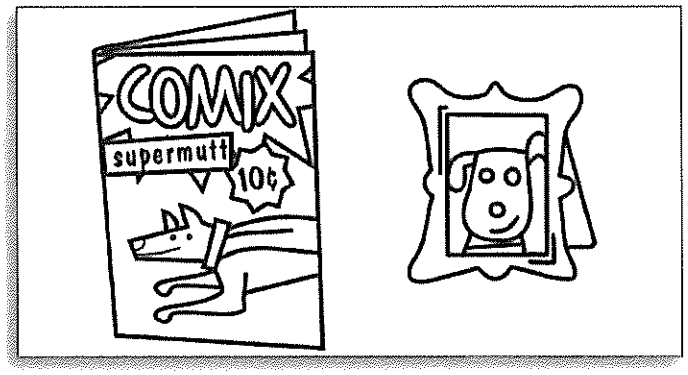

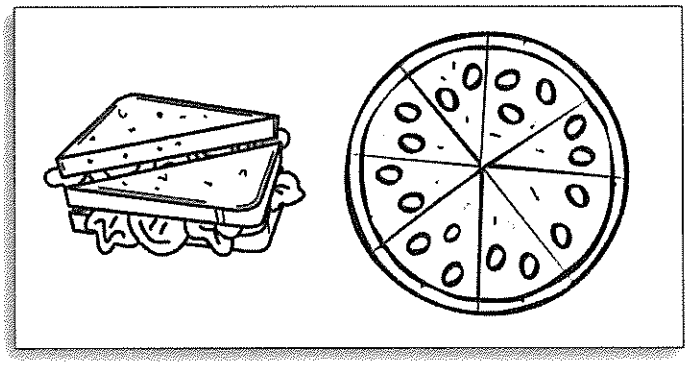

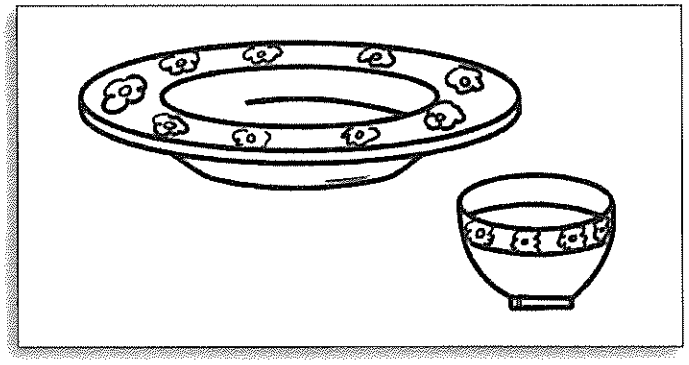

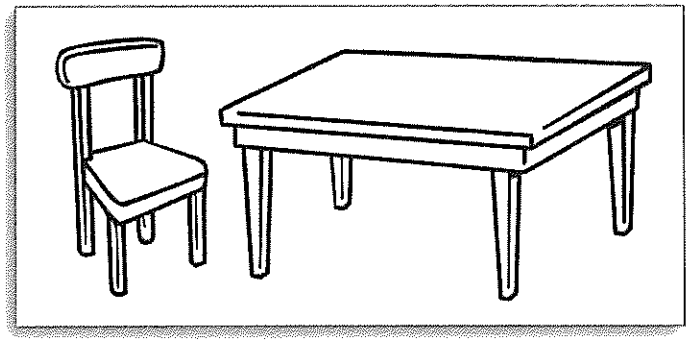

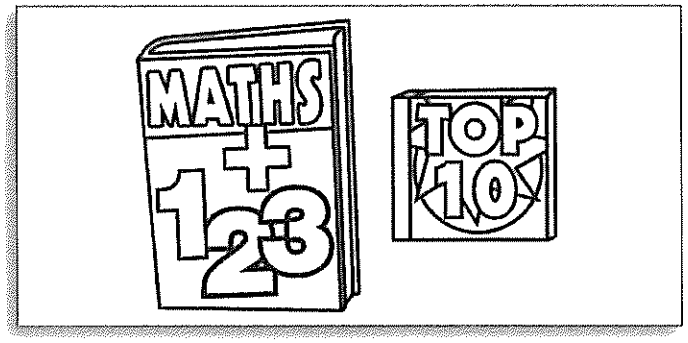

Draw something in your classroom that is bigger than this book.

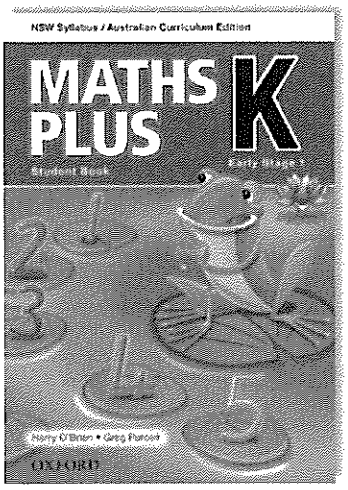

Friday Week 2, Term 4

Kindergarten

Week 3

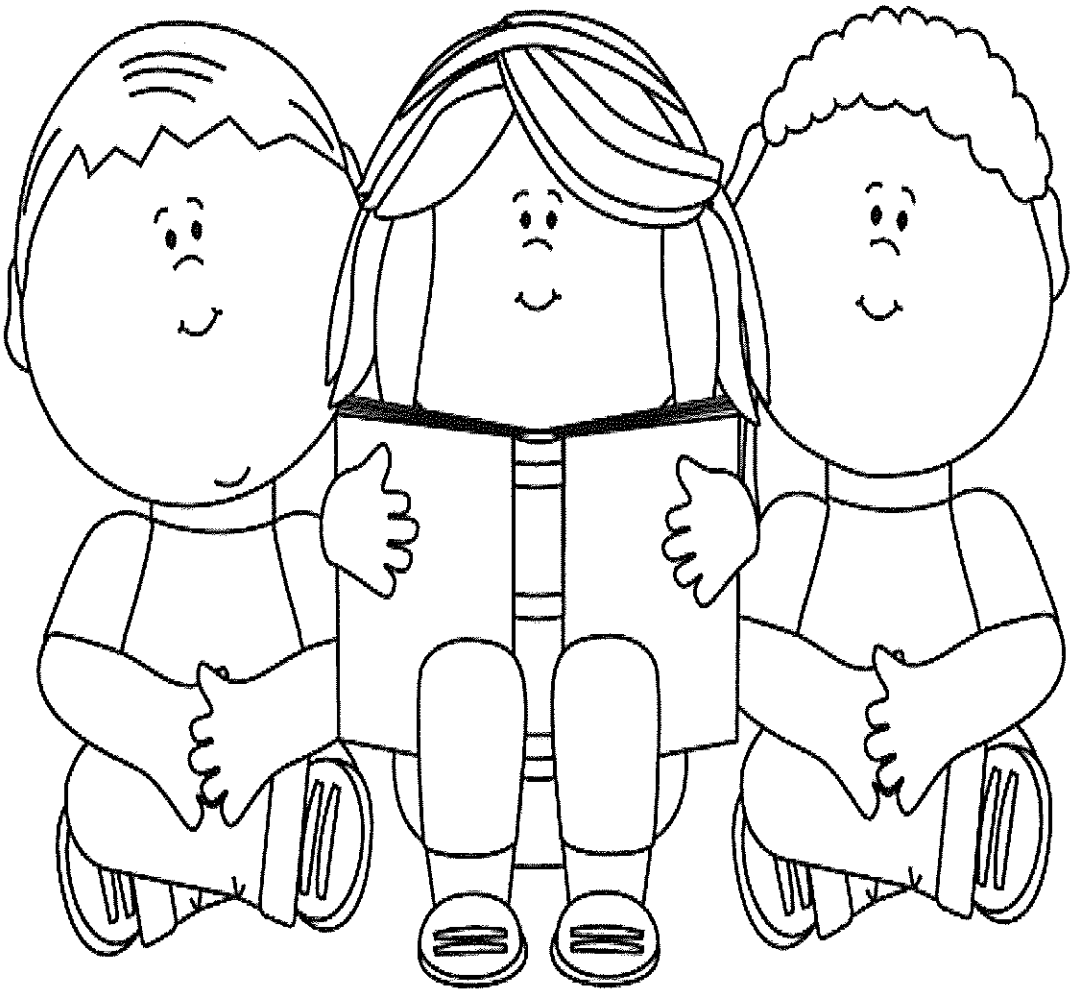

Term 4 Week 3

Each day complete Look, Cover, Write, Check. If this is too hard just practice reading the words. If this is easy try putting the words into sentences.

	Monday	Tuesday
had		
the		
went		
came		
they		
	Wednesday	Thursday
had		
the		
went		
came		
they		

Monday Week 3, Term 4

Australian Animals Dot to Dot Activity

Koala

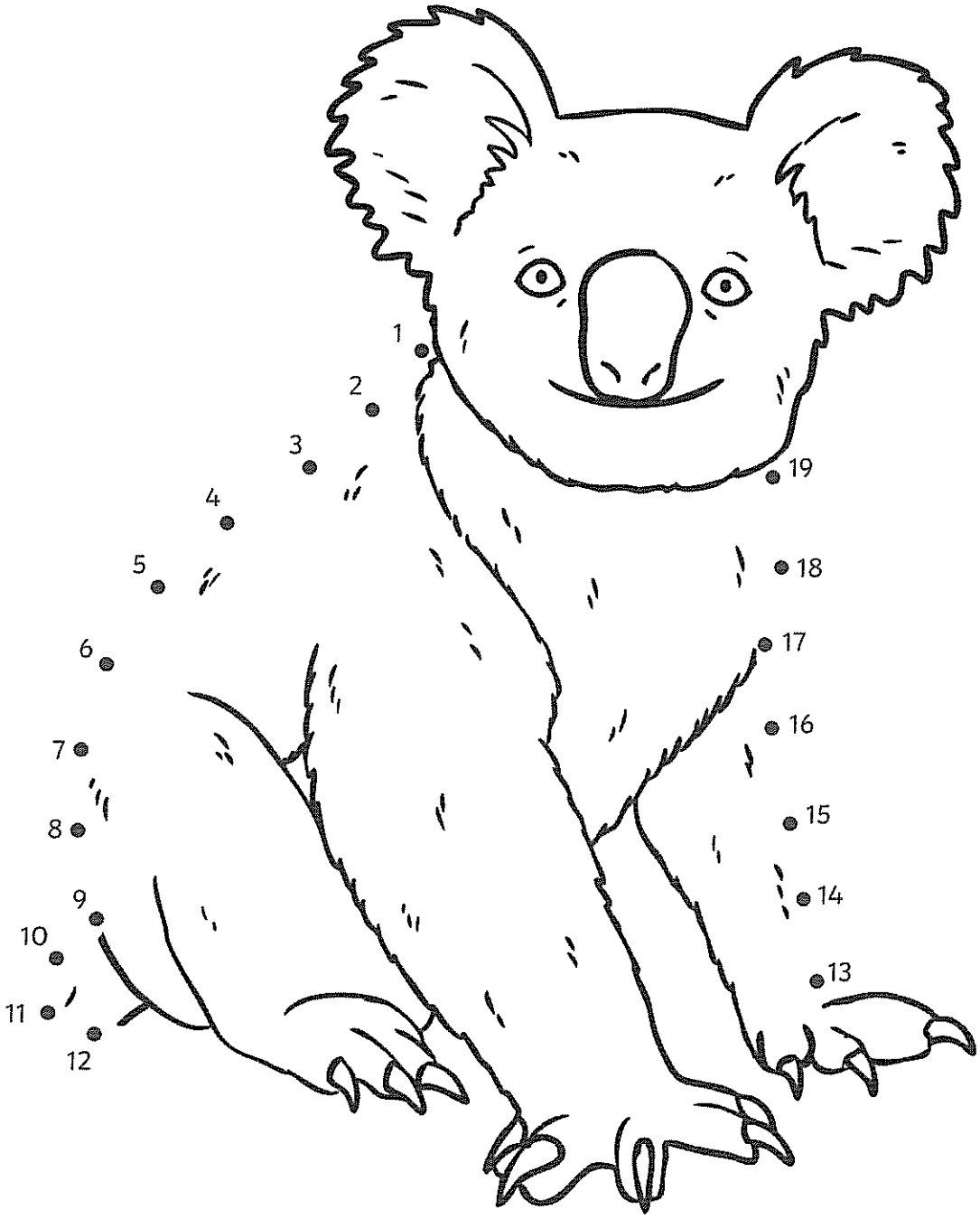

Wallaby

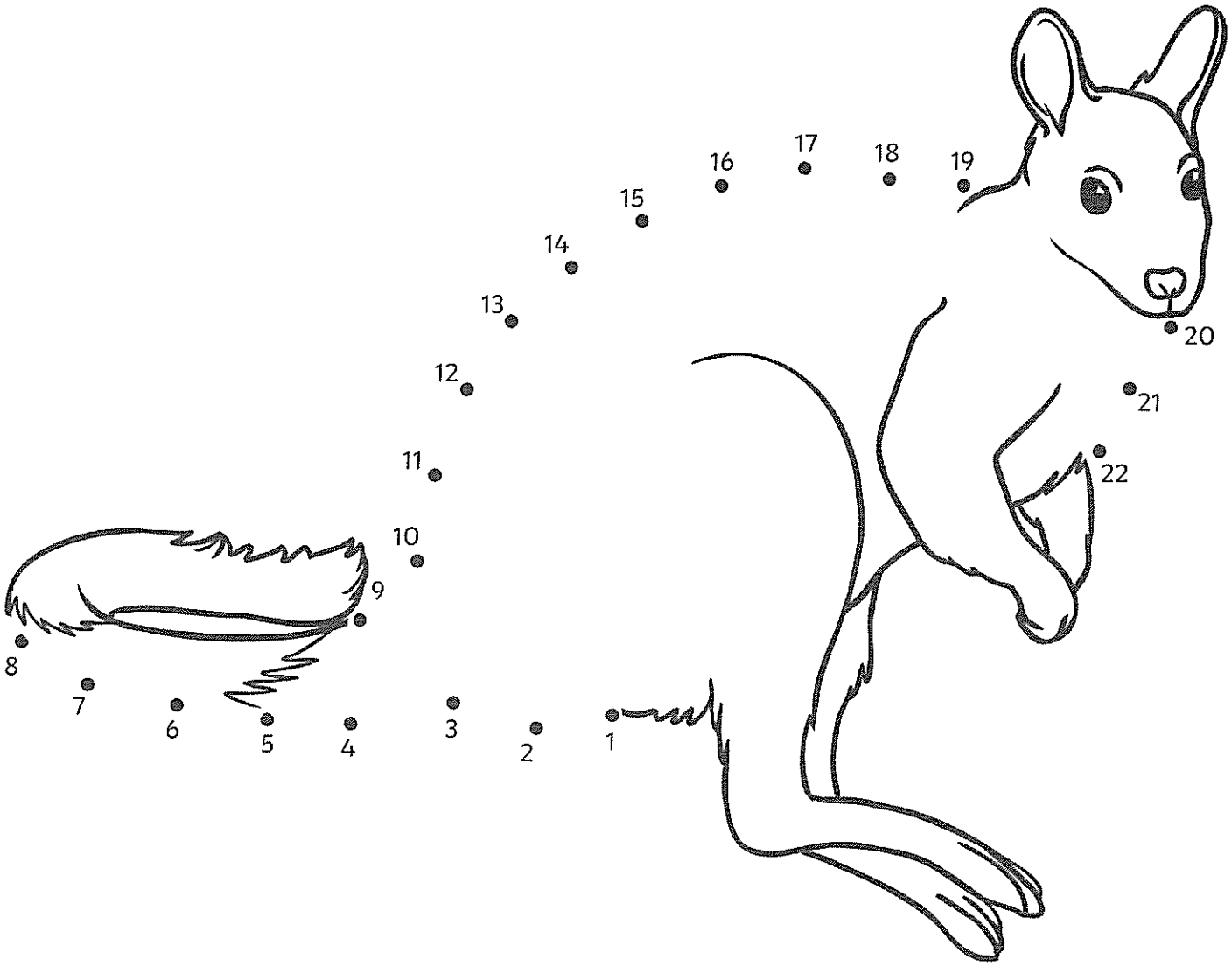

What is your favourite celebration?

People like celebrations for many different reasons. Some people like them because they have a special cake.

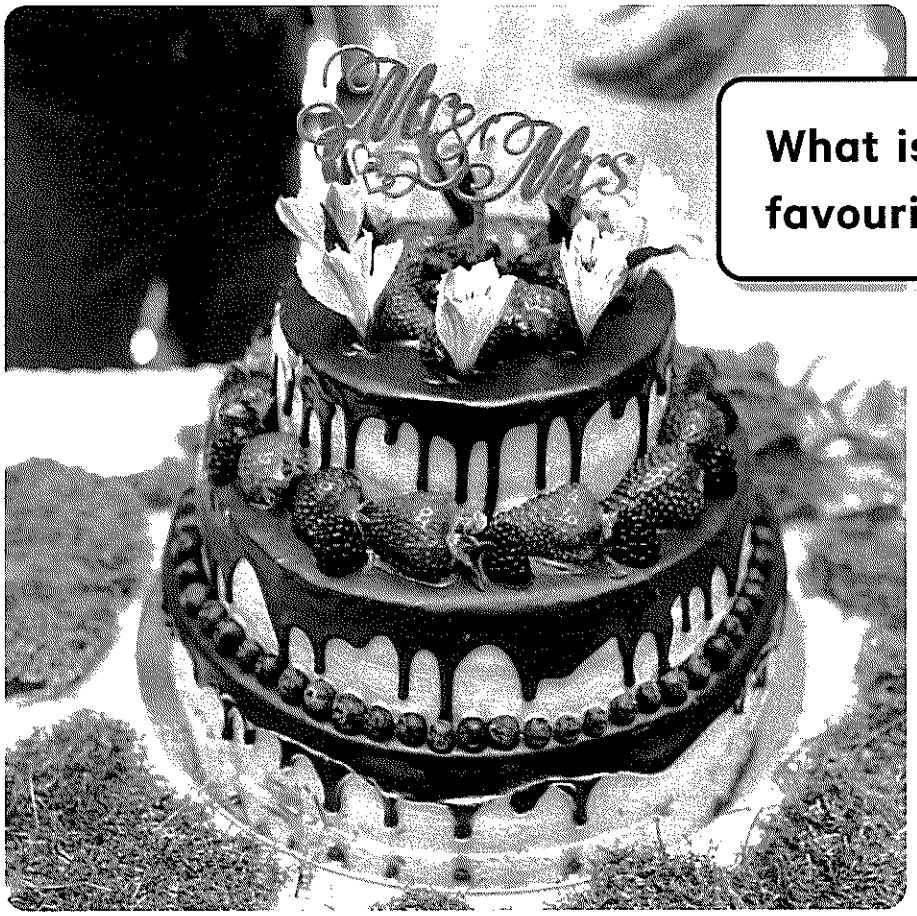

1 ▶ Watch the video about celebration cakes.

What celebration do you think this cake is for?

What other special celebration cakes did you see?

What is your favourite cake?

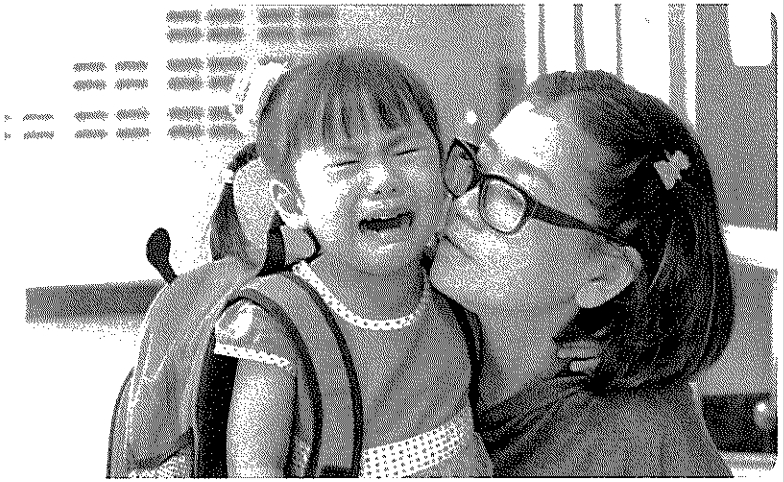

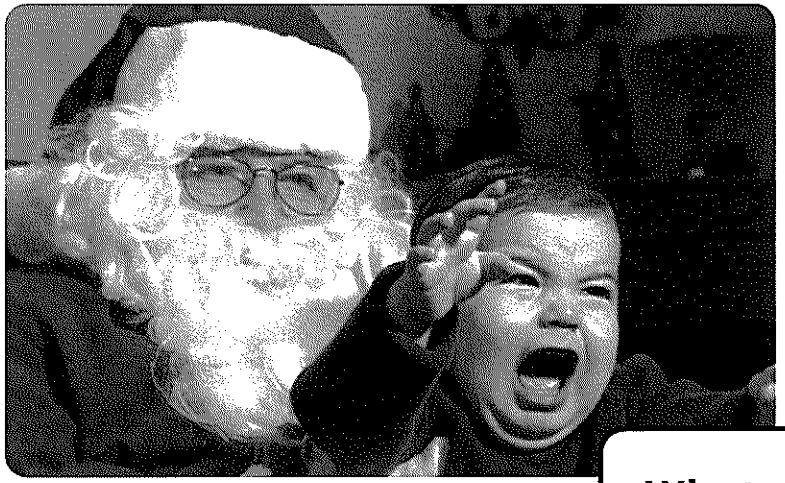

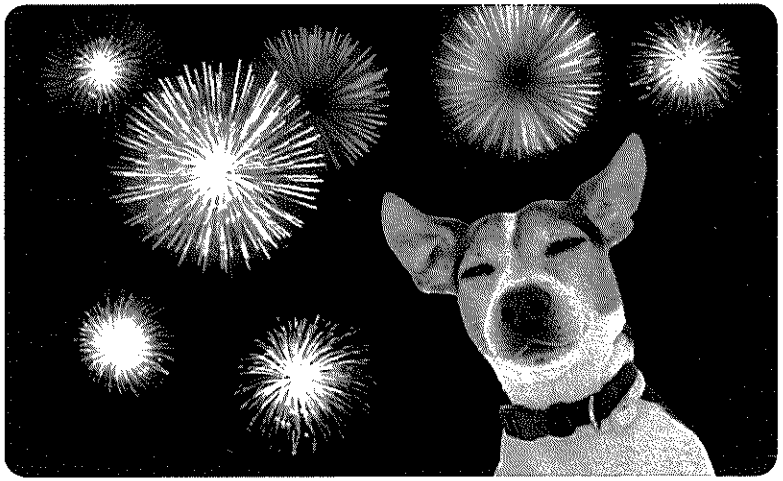

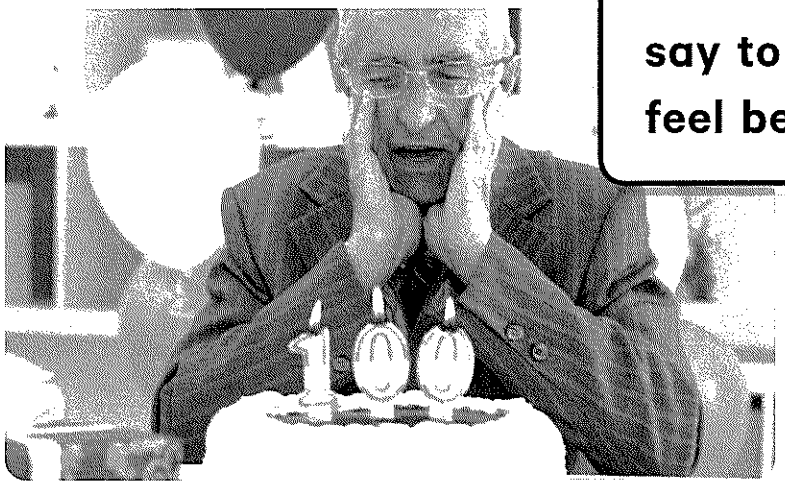

4 Not everyone feels the same way about celebrations. Imagine you are these people and the dog. Act out how they are feeling.

What could you say to make them feel better?

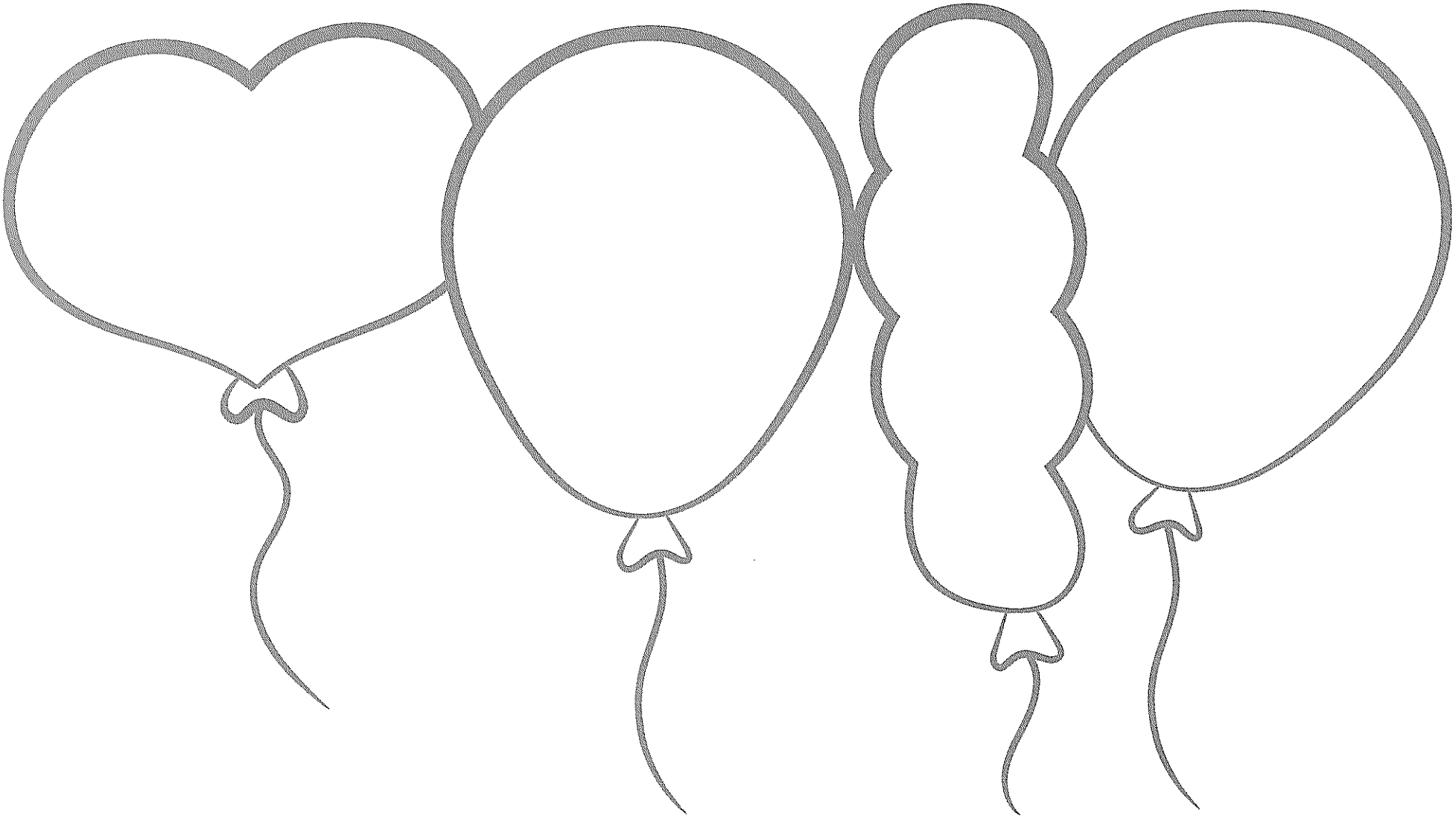

6 Fill the balloons with the things you like about your favourite celebration.

© Inquisitive Pty Ltd

9 Plan a celebration for your class to celebrate 100 days of school.

© Inquisitive Pty Ltd

Tuesday Week 3, Term 4

Wednesday Week 3, Term 4

Finding the Volume by Counting Cubes

What is the volume of each shape below?

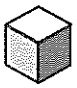 = 1 cubic unit

1.

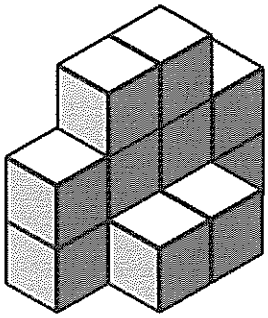

2.

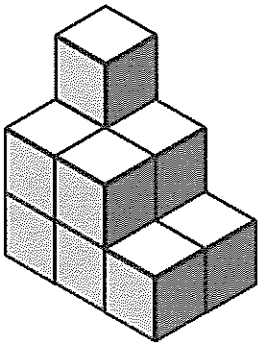

3.

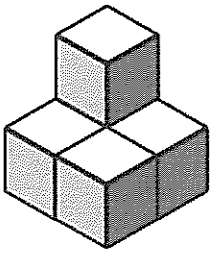

4.

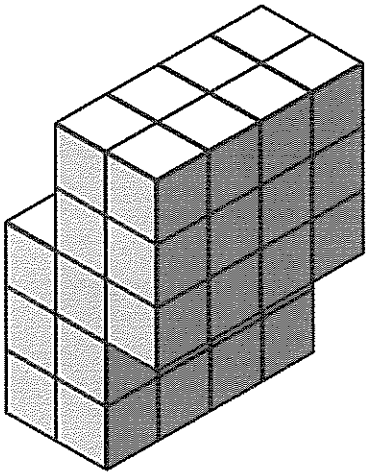

5.

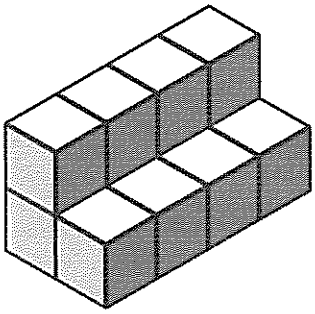

6.

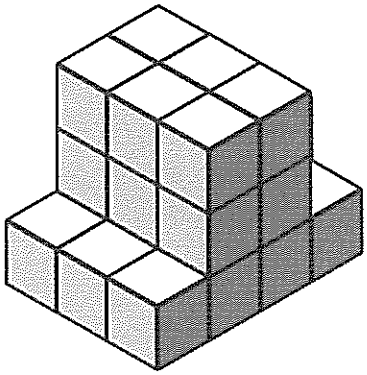

7.

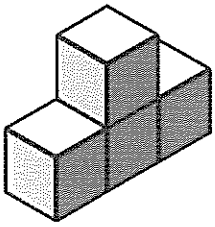

8.

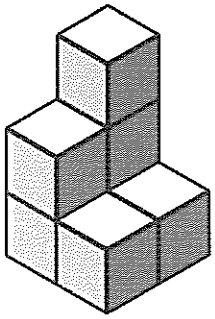

9.

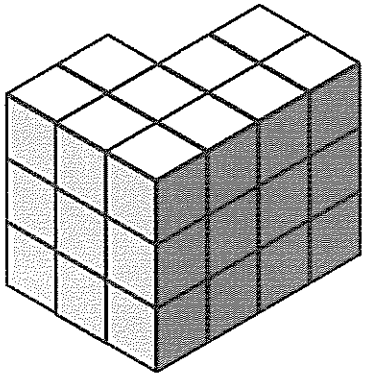

10.

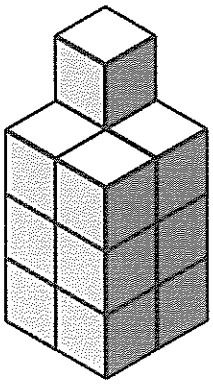

Finding the Volume by Counting Cubes **Answers**

1. 12 cubic units
2. 11 cubic units
3. 5 cubic units
4. 44 cubic units
5. 12 cubic units
6. 24 cubic units
7. 4 cubic units
8. 7 cubic units
9. 30 cubic units
10. 13 cubic units

My Body

Learning Objective: I can name the parts of my body.

- ☐ Developing
- ☐ Consolidating
- ☐ Achieved

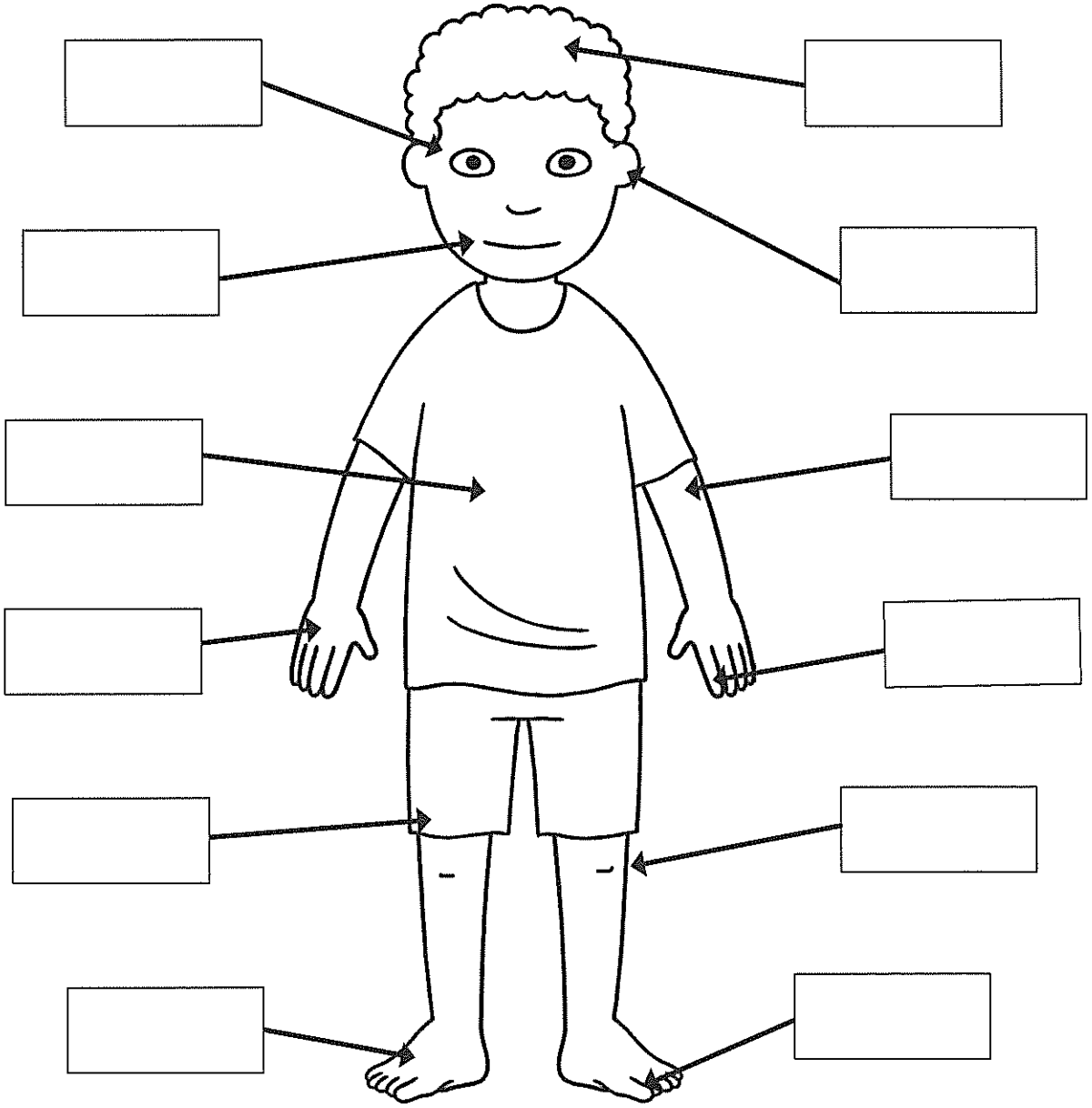

visit twinkl.com.au

stomach	leg	head	mouth	arm	knee
ear	hand	foot	finger	toe	eye

Thursday Week 3, Term 4

Comparing volumes

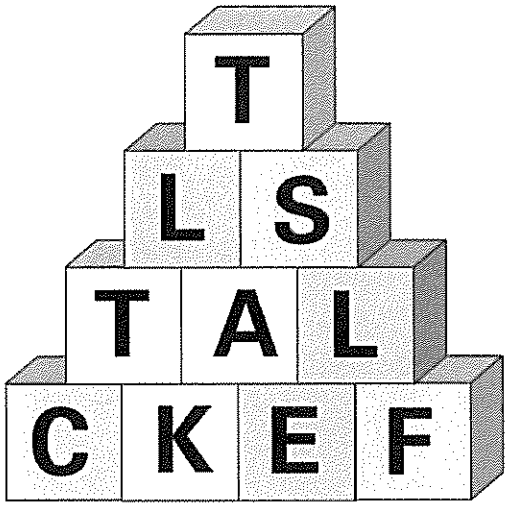

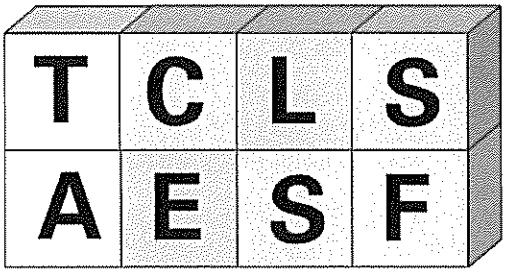

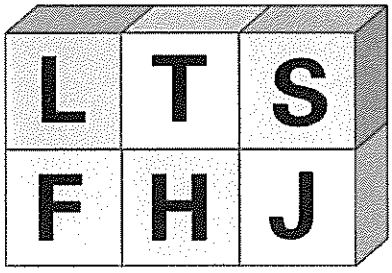

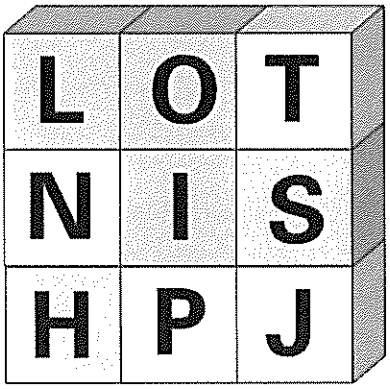

Circle the larger stack in each group.

Discuss with a friend how you know the stacks you chose were larger.

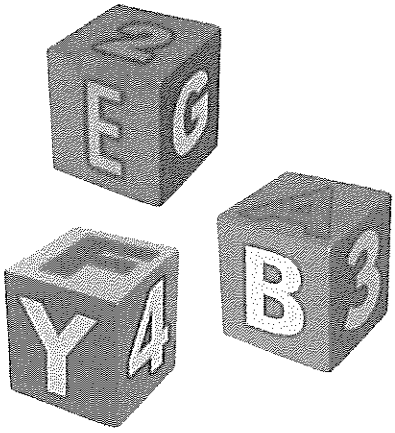

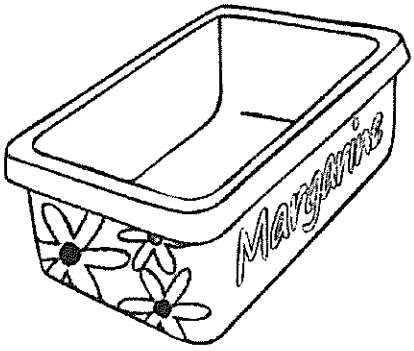

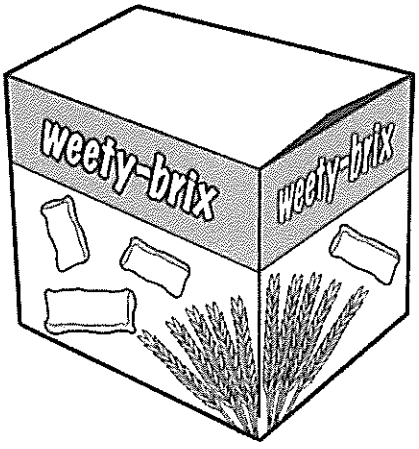

Fill these containers with cubes to find the larger one then colour it.

Friday Week 3, Term 4

Friday Spelling test

Have someone test you on your weekly spelling words.

Term 4 Week 1	Term 4 Week 2
Term 4 Week 3	

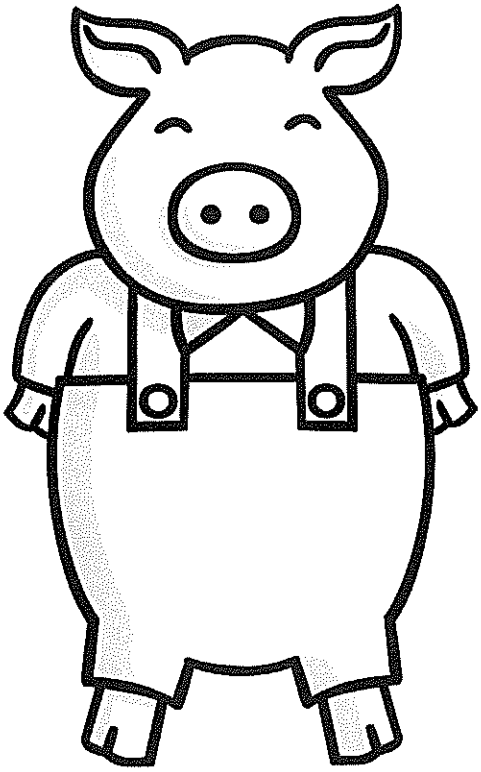

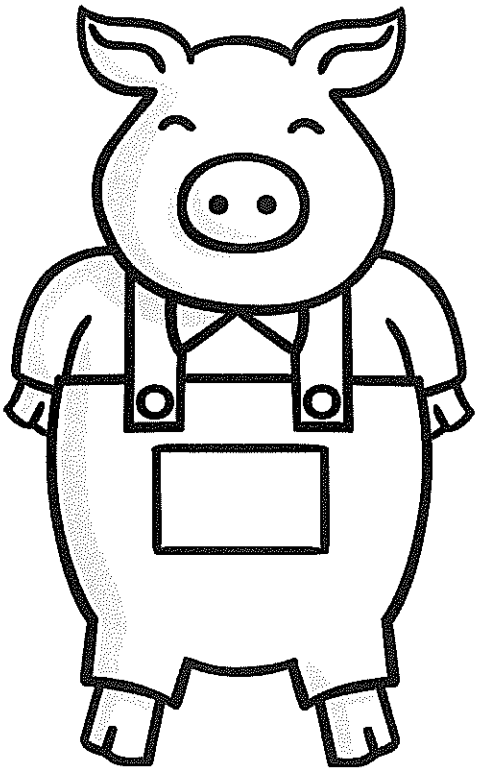

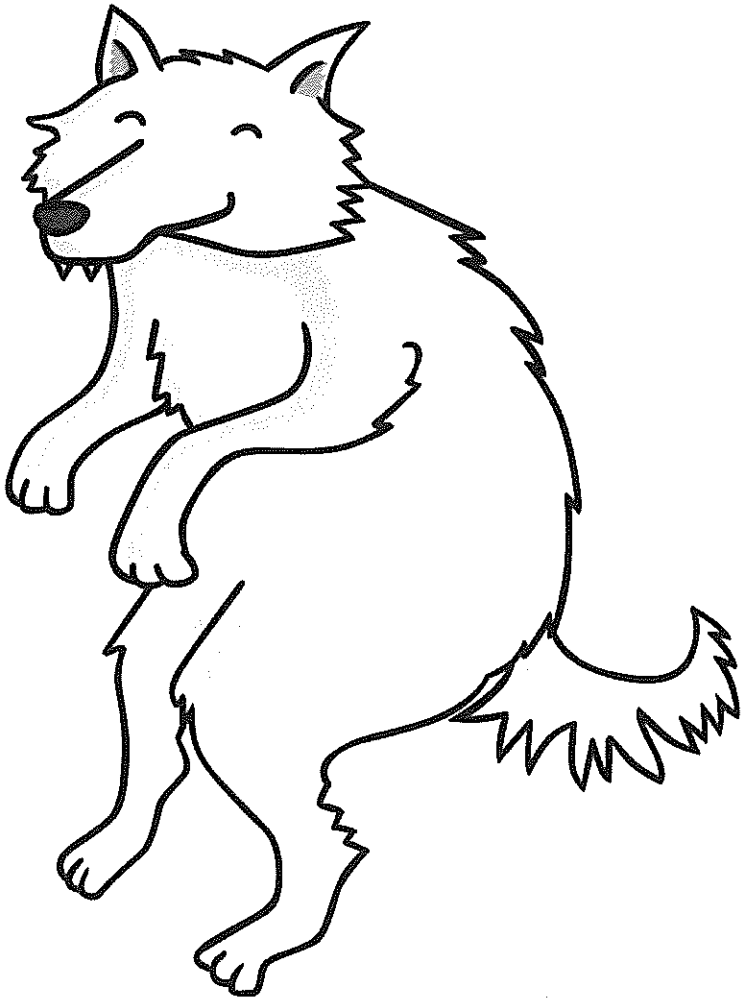

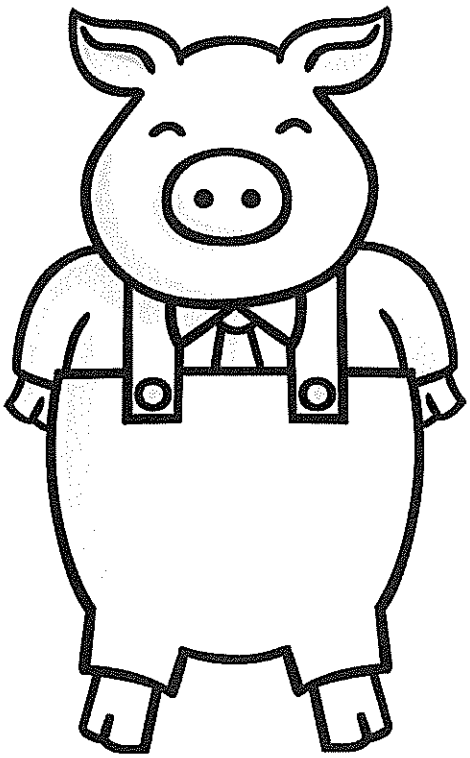

twinkl www.twinkl.co.uk
Copyright © 2010 twinkl Ltd

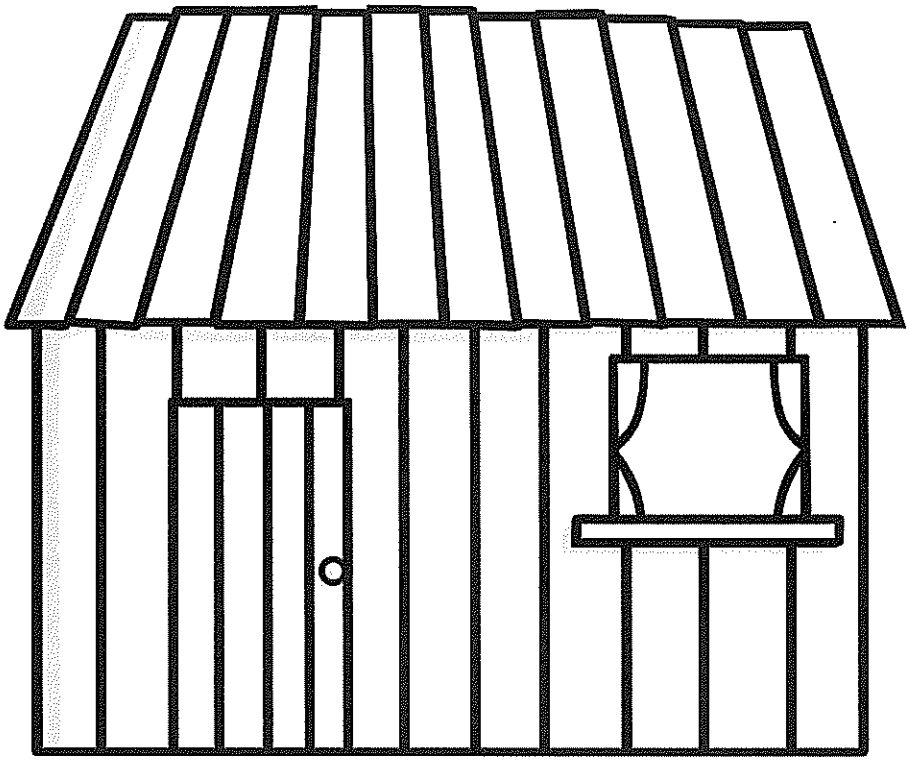

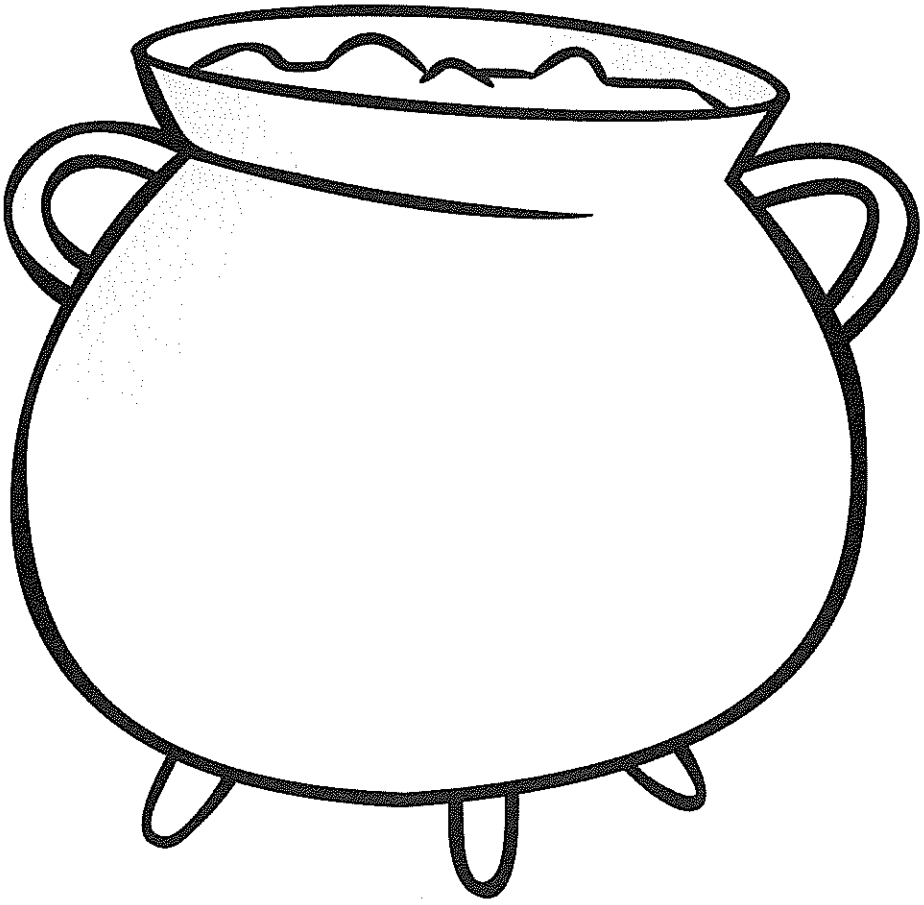

twinkl www.twinkl.co.uk
Copyright © 2010 twinkl Ltd

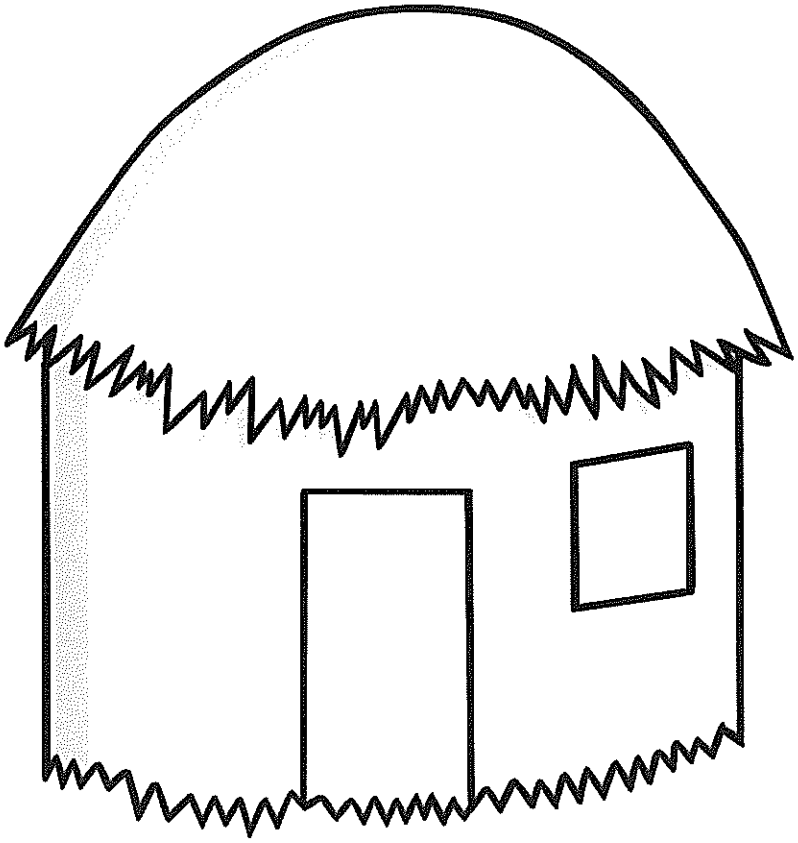

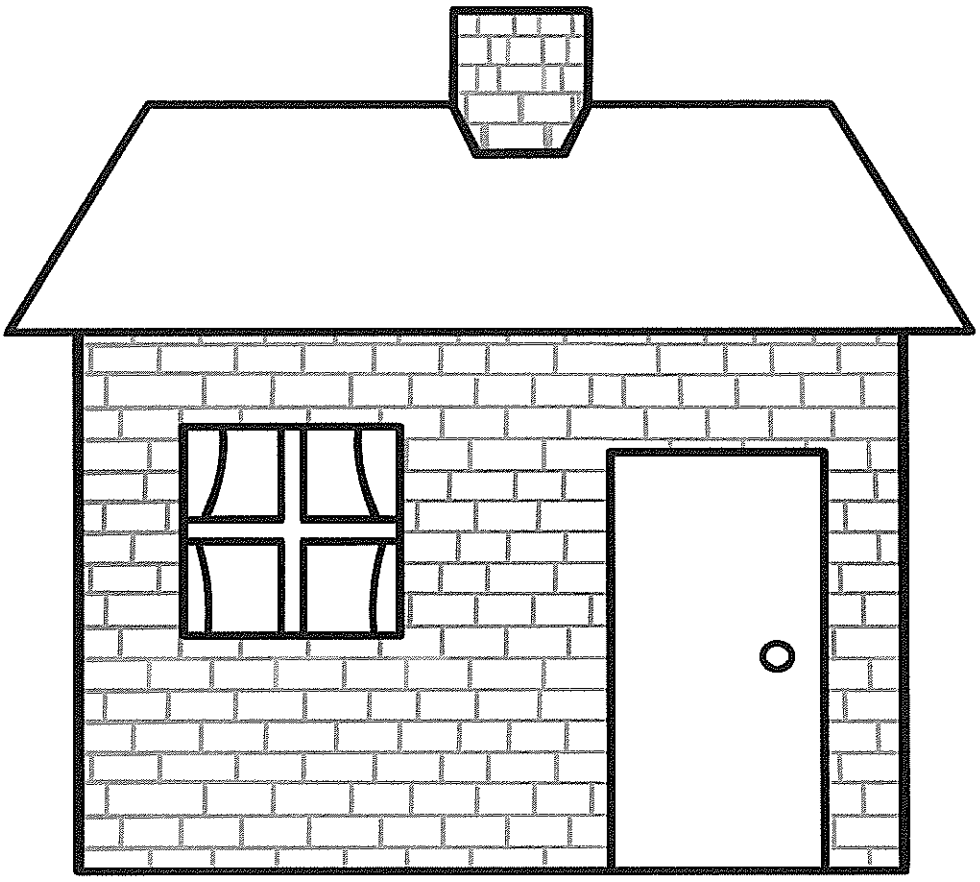

twinkl www.twinkl.co.uk
Copyright © 2010 twinkl Ltd